THE VILLAGE
INTERNATIONAL SCHOOL
"We Nurture Dreams"

QUESTION BANK

Grade 1- MATHEMATICS

Chapter 1- What We Know

Q.No.	Questions and Answers
1	1. Tick the pictures that are same 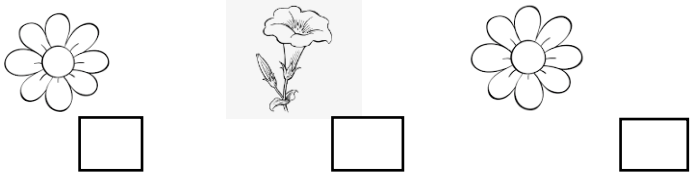 **Answer**: 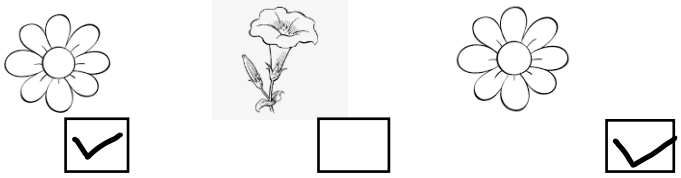
2	1. Colour the set that has more things. 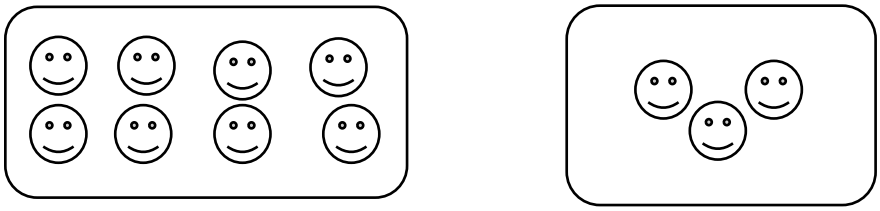 **Answer** : 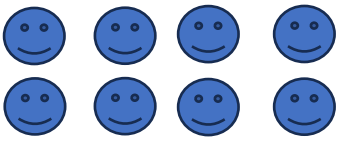
3	Circle the part that belongs to the first picture.

	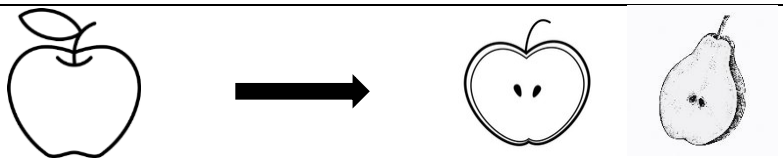 2. **Answer :** 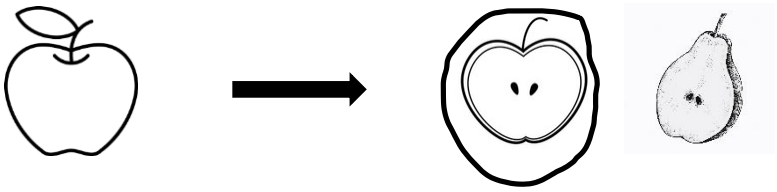
4	The object which can roll is _____. a) 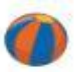 b) 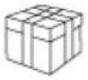 c) 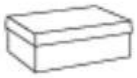 **Answer : a**
5	Name the shape. 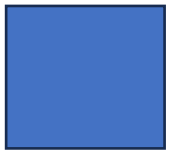 _____ **Answer : Square**
6	Tick( ) what comes next. 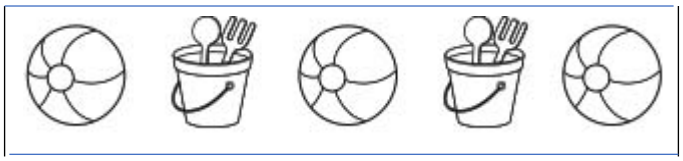 **Answer :** 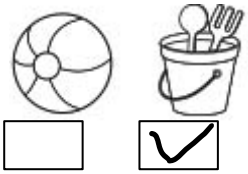

7	1. Match each object to its correct shape. 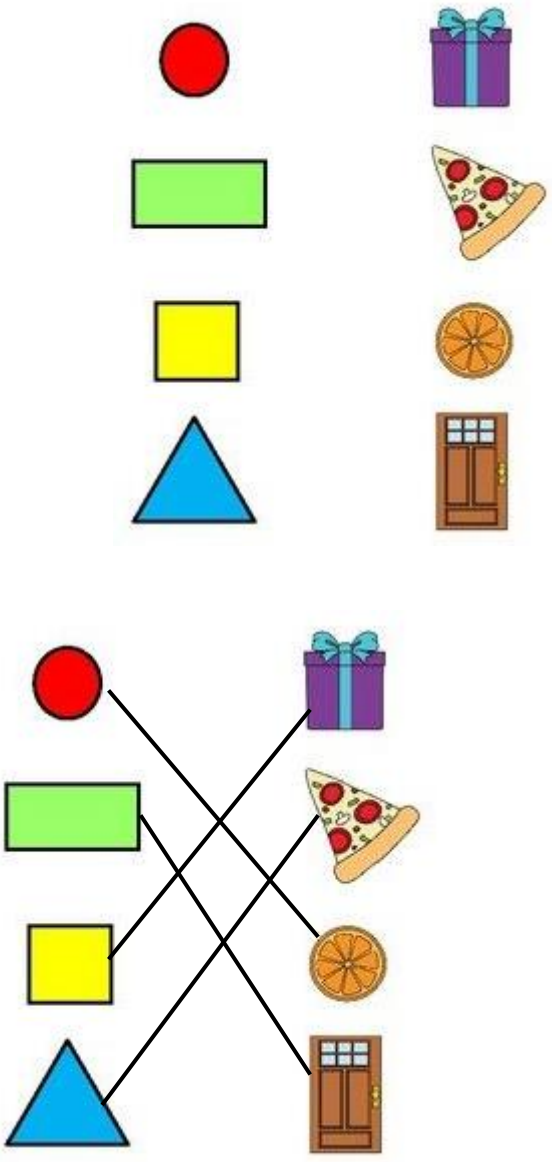 **Answer :**
8	Identify and colour the shape. a) Circle b) Triangle 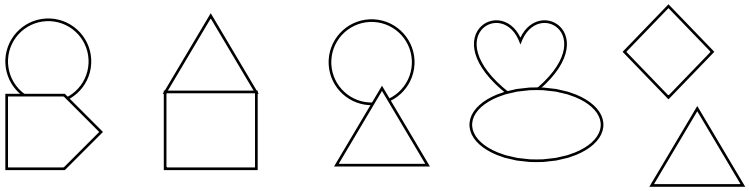 **Answer** : c) Circle 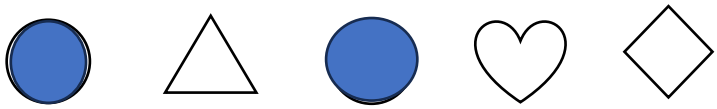

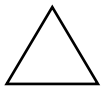

	d) Triangle 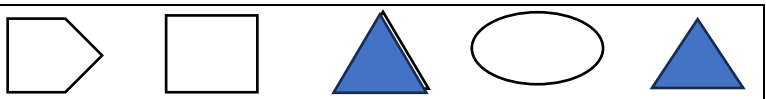
9	Write the names of the shapes. a) 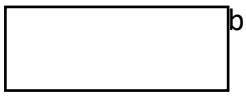 b) 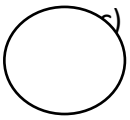 c) 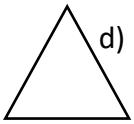 d) 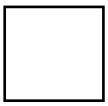 **Answer: a) Rectangle** **b) Circle** **c) Triangle** **d) Square**
10	Circle the flower at the bottom. 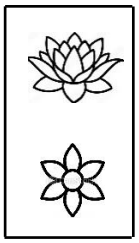 **Answer :** 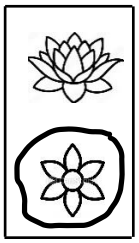